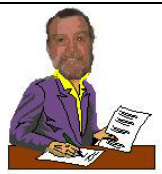

Perimeter of Sectors

1 Find the Perimeter of these sectors

1 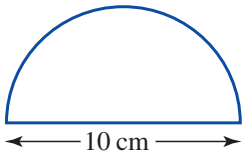	**2** 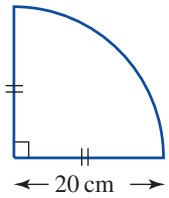	**3** 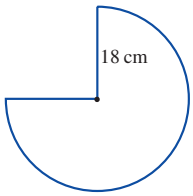
4 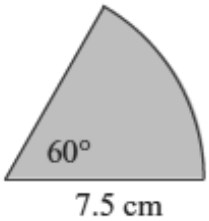	**5** 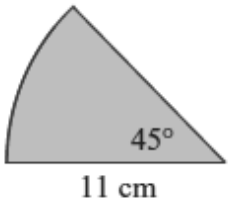	**6** 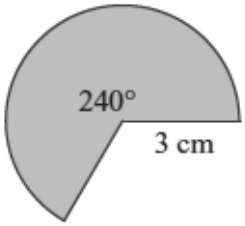
7 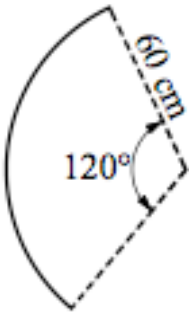	**8** 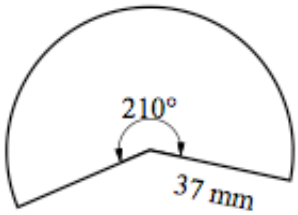	**9** 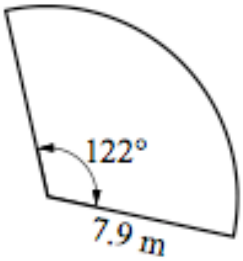

ANSWERS

Question 1

1	**2**	**3**
4	**5**	**6**
7	**8**	**9**